FINE ARTS AND DESIGN ENTRANCE EXAMINATION - 2025

SYLLABUS for B. Design (Interior Design)

Paper – F

(for candidates applying for admission into B. Design (Interior Design))

Time: 180 Minutes Marks: 200

The paper consists of six parts:

A.	G K & Current affairs	(20 marks)
B.	General Art	(20 marks)
C.	Communication Skills	(50 marks)
D.	Illustrative, Analytical and Design Ability	(50 marks)
E.	Memory Drawing	(30 marks)
F.	Colour co-ordination	(30 marks)

FINE ARTS AND DESIGN ENTRANCE EXAMINATION - 2025

Model Paper for B. Design (Interior Design) Entrance test

Paper – F

G.K. & Current Affairs (20 questions) **20 Marks**

Choose the right answer from A, B, C, D and write the selected answer (i.e., A, B, C or D) in the bracket provided.

1) The President of India is _____ [**A**]
   A. Droupadi Murmu
   B. Ramnath Kovind
   C. Pratibha Devi Singh Patil
   D. Pranab Mukherjee

2) Osama Bin Laden was shot dead in_____ [**C**]
   A. Dubai
   B. Muscat
   C. Pakistan
   D. Afghanistan

3) British Prince Williams was married to_____ [**D**]
   A. Angelina Jolie
   B. Julia Roberts
   C. Jennifer Lopez
   D. Catherine Middleton

4) The capital of Ladakh is_____ [**B**]
   A. Dharamsala
   B. Leh
   C. Srinagar
   D. Gangtok

5) Golden Temple in Amritsar Punjab is surrounded by [**A**]
   A. Water
   B. Green lawns
   C. Flowering trees
   D. Sand dunes

6) Speaker of Lok Sabha is_____ [**A**]
   A. Om Birla
   B. Sumitra Mahajan
   C. Ambica Soni
   D. Renuka Choudhary

7) Vivekananda Rock is in the_____ [**C**]
   A. North of India
   B. West of India
   C. South of India
   D. East of India

8) The ruling party in Gujarat state is_____ [**C**]
   A. Congress
   B. AIDMK
   C. BJP
   D. RJD

9) Sericulture, is a study of_____ [**C**]
   A. Plants
   B. Sea
   C. Silkworms
   D. Fish

10) The name of the State Emporium of Handicrafts and Handlooms of Andhra Pradesh is [**D**]
   A. Mriganayani
   B. Cauvery
   C. Kairali
   D. Lepakshi

11) The Volcano eruption in ice land caused smoke in the skies and interrupted mainly [**B**]
   A. Sea traffic
   B. Air traffic
   C. Road traffic
   D. People

12) The most famous food item during Ramzan month in Hyderabad is [**C**]
   A. Biryani
   B. Khurbani ka meetha
   C. Haleem
   D. Mirchi ka salan

13) The twin cities of Hyderabad and Secunderabad are connected by [**B**]
   A. Himayathsagar lake
   B. Hussainsagar lake
   C. Osmansagar lake
   D. Gandipet lake

14) Rabindranath Tagore won the Nobel Prize for his collection of poems called [**B**]
   A. Shraddhanjali
   B. Gitanjali
   C. Swarnanjali
   D. Divyanjali

15) The Chief Minister of Tamil Nadu is [**C**]
   A. Mamatha Banerjee
   B. Jayalalitha
   C. M. K. Stalin
   D. Edappadi K. Palaniswami

16) The intersecting lines on the globes and maps are [**C**]
   A. Latitudes
   B. Longitudes
   C. Geographic grids
   D. None of the above

17) Myopia is associated with [**B**]

A. Nose
B. Eyes
C. Throat
D. Ears

18) The system of competitive examination for civil services was accepted in principle in the year [**B**]

A. 1833
B. 1853
C. 1947
D. 1950

19) Brass gets discoloured in air because of the presence of which gas in the air? [**B**]

A. Oxygen
B. Hydrogen sulphide
C. Carbon-di-oxide
D. Nitrogen

20) A pencil point is made out of [**A**]

A. Graphite
B. Charcoal
C. Silicon
D. Lead

FINE ARTS AND DESIGN ENTRANCE EXAMINATION - 2025

Model Paper for B. Design (Interior Design) Entrance test

Paper – F

GENERAL ART (20 questions) **20 marks**

Choose the right answer from A, B, C, D and write the selected answer (i.e., A, B, C, D in the bracket provided

1) Which Renaissance artist painted one of the world's most famous painting, Monalisa? [**D**]
   A. Raphael
   B. Michelangelo
   C. Botticelli
   D. Leonardo da Vinci

2) Ajanta and Ellora caves are located in which state [**C**]
   A. West Bengal
   B. Karnataka
   C. Maharashtra
   D. Gujarat

3) Pyramids were constructed by Egyptian Kings for the purpose of [**B**]
   A. As victory monuments
   B. Burying the dead royal family members
   C. Creating Art awareness for Egyptian people
   D. Performing wedding ceremonies

4) Cave Paintings were done during [**D**]
   A. Modern Times
   B. B.C
   C. A.D
   D. Pre Historic Times

5) Hampi Vijaynagar is famous for [**B**]
   A. Murals
   B. Sculptures
   C. Gardens
   D. Industries

6) Which Indian artist has taken the citizenship of Qatar in the Middle East [**C**]
   A. Ramkumar
   B. Satish Gujral
   C. M.F.Hussain
   D. Akbar Padamsee

7) Posters are used for [**B**]
   A. Just like that
   B. Publicity Purpose/Information to all in General
   C. For religious purpose
   D. Marriage purpose

8) Raja Ravi Varma was a well known [**D**]
   A. Sculptor
   B. Theatre personality
   C. Writer
   D. Painter

9) Colour wheel has how many primary colours? [**C**]
   A. Four colours
   B. Two colours
   C. Three colours
   D. Five colours

10) The colours (dyes) used in Kalamkari paintings and block prints are made from [**D**]
   A. Chemical dyes
   B. Polyester
   C. Fruits
   D. Vegetable & minerals

11) Kondapalli toys Handicrafts industry is located in [**D**]
   A. Warangal district
   B. Adilabad district
   C. Kurnool district
   D. Krishna district

12) Taj Mahal was built in the memory of [**D**]
   A. Rukhsana Begum
   B. Noorjehan
   C. Anarkali
   D. Mumtaz

13) Thousand Pillar Temple is situated in [**C**]
   A. Siddipet
   B. Anantapur
   C. Warangal
   D. Vishakhapatnam

14) Borra caves are located near [**D**]
   A. Tirupati
   B. Vijayawada
   C. Hyderabad
   D. Visakhapatnam

15) Calligraphy means [**B**]
   A. Kind of dance form
   B. Beautiful handwriting
   C. To cook a special dish
   D. Pretty design

16) The themes of Ajanta paintings were based on [**B**]
   A. Hindu religion
   B. Buddhism
   C. Christianity
   D. Sikhism

17) Sistine Chapel ceiling paintings were painted by [**B**]
   A. Raphael
   B. Michelangelo
   C. Caravaggio
   D. David

18) Miniature painting in India was patronized by [**A**]
   A. Kings and noble men
   B. Merchants
   C. Traders
   D. Commoners

19) Folk Arts are the art forms of [**A**]
   A. Urban people
   B. Rural (Village) people
   C. Tribals
   D. Traditional people

20) Art is a form of [**D**]
   A. Dance
   B. Theatre
   C. Music
   D. Self expression

FINE ARTS AND DESIGN ENTRANCE EXAMINATION - 2025

Model Paper for B Design (Interior Design) Entrance test

COMMUNICATION SKILLS

Total marks: 50

PART A **(5x3 = 15)**

QA1. In what ways is the use of a bicycle more advantageous than that of a motor cycle?

a) _____
b) _____
c) _____

QA2. Expand the following acronyms:

a) CPU_____
b) CRPF_____
c) NGO_____

QA3. Which of the following would you do in order to lower your carbon foot print? Give reasons in a couple of sentences.

a. Travel by bus, b. buy frozen foods, c. use air conditioners, d. eat fresh food

QA4. Compare the benefits of YOGA and GYM on your physique.

a) _____
b) _____
c) _____

QA5. Which of the following expresses Mahatma's teaching for self-reliance? Give reasons in a sentence.

a) Vegetarianism, b) non-violence, c) khadi d) fasting

_____
_____
_____

PART B (2x5 = 10)

QB1 Use any four words from the following and create a one sentence story:

a) School, afraid, teacher, difficult, tomorrow, candle, pen

b) Ice-cream, car, water, child, parents, hurry, dance

PART - C **(1 X 15 = 15)**

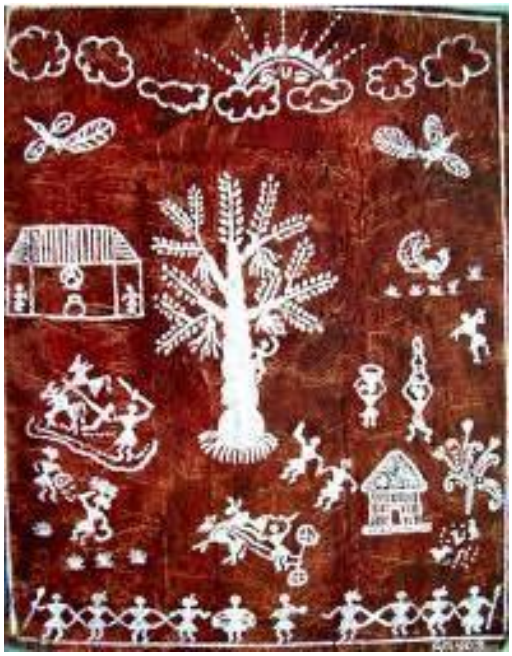

Q. Describe the scene of the following painting. Write your interpretations about it giving names to the characters. Relate the scene to the present situation.

Part D (5 x 2 = 10)

Write in one sentence in a bubble what each of the characters is thinking:

a)

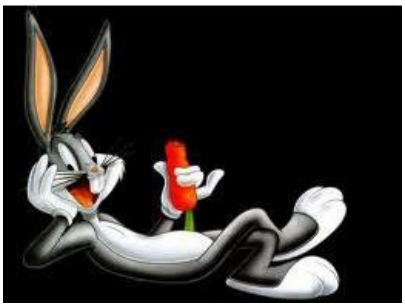

b)

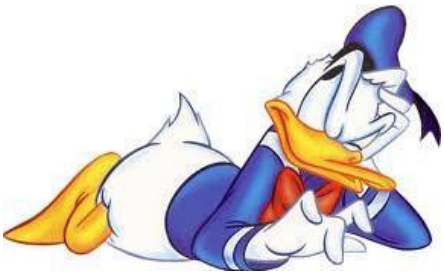

c)

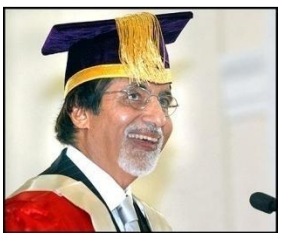

d)

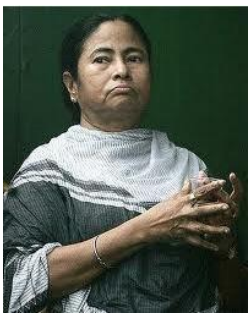

e)

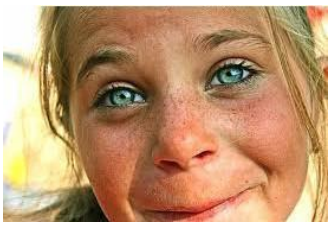

FINE ARTS AND DESIGN ENTRANCE EXAMINATION - 2025

Model Paper for B Design (Interior Design) Entrance test

Illustrative, Analytical and Design Ability

Total Marks: 50

Answer all the question. Each question carries 10 marks.

1.

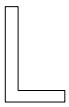

An 'L' shaped element is shown below. Using 4 such elements draw at least four different forms, suggesting enclosed single spaces.

2.

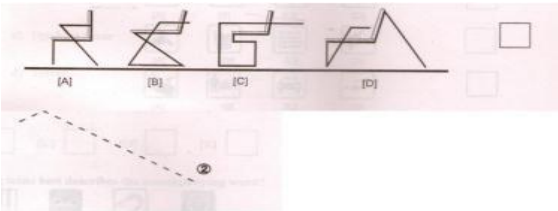

Each of the following represents the silhouette of a rigid chair with arm rests.

i) Which of them is not stable at all?

ii) Modify the chair for stability and draw in the space given.

3.

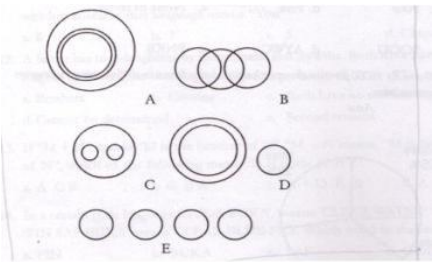

Each of the questions given below contains three groups of things. You are to choose from the following numbered diagrams, the diagram that depicts the correct relationship among the three groups of things in each question.

i) India, Bihar, UP
ii) Carrot, Food, Vegetables
iii) Cricket, Football, Hockey
iv) Lake, River, Water

4.

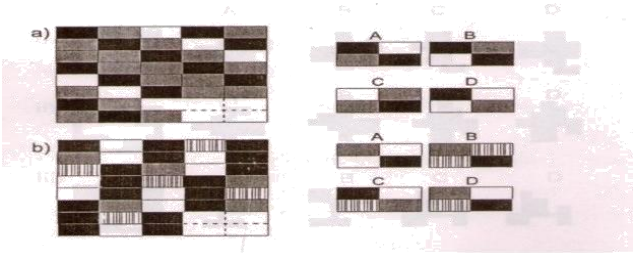

Complete the pattern from the options given below.

5. Draw and answer the following in the space provided:

i) Any two uses of pencil of length 20 cm other than normal use.
ii) If the pencil size is proportionately increased by 100 times .Draw any one use of it.

FINE ARTS AND DESIGN ENTRANCE EXAMINATION - 2025

Model Paper for B Design (Interior Design) Entrance test

Memory Drawing

Total Marks: 30

6. Draw proportionately in the space provided below a pen holder with two pencils and a pen. Assume light falling on the objects from above at an angle of 45^0 from left and accordingly show light and shade effects.
(Note: only free hand drawing in pencil)

Colour Co-ordination

Total Marks: 30

7.

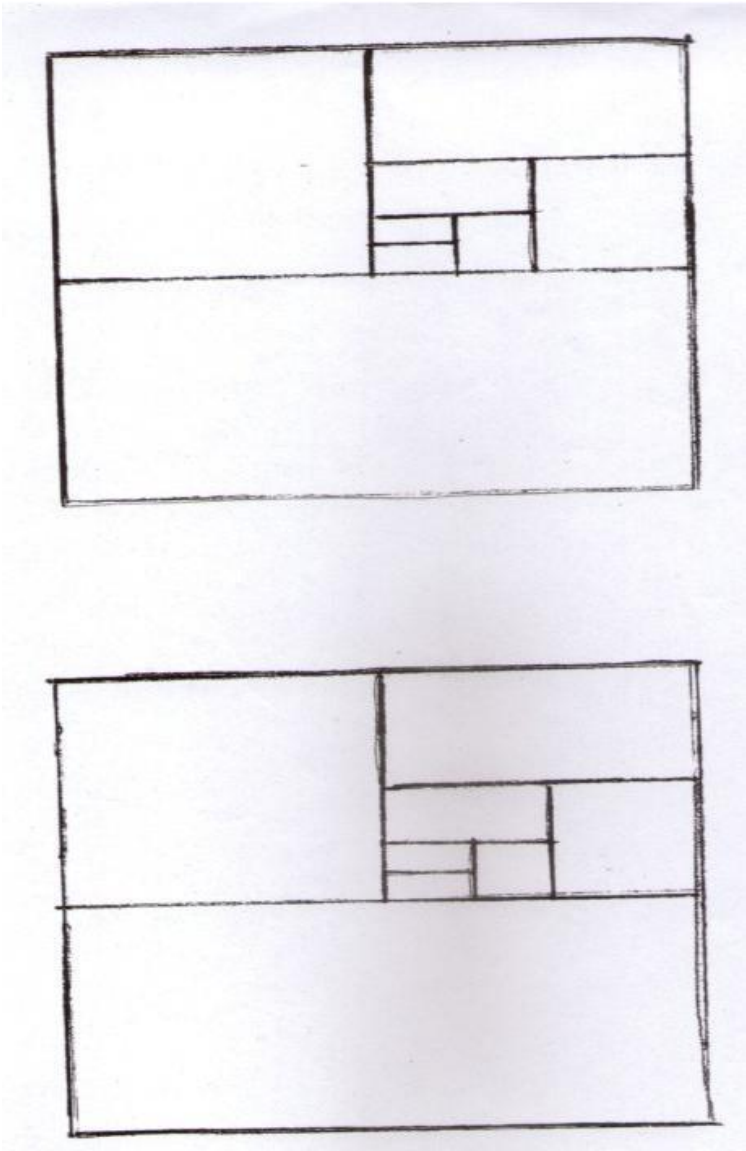

Colour the images given below by choosing suitable colour schemes to indicate any two of the following.
(Note: Use only colour pencils or crayons)

a) Arctic Zone
b) Nature
c) Railway platform
d) Festivity